OYSTER MATH

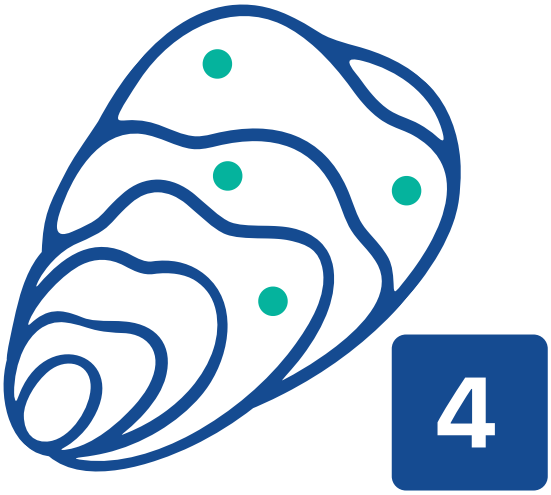

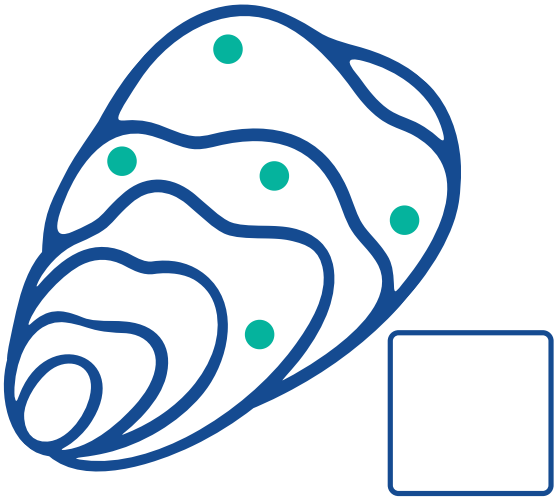

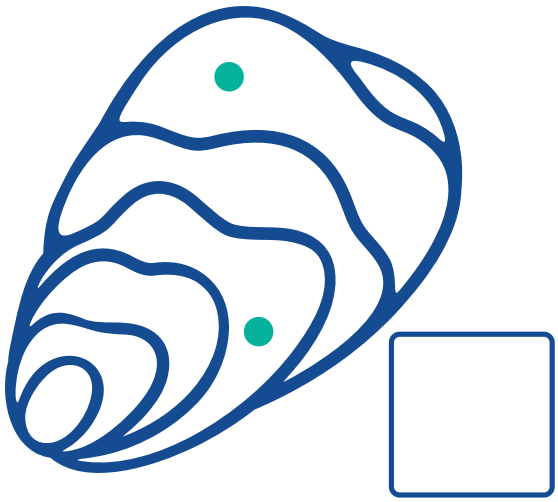

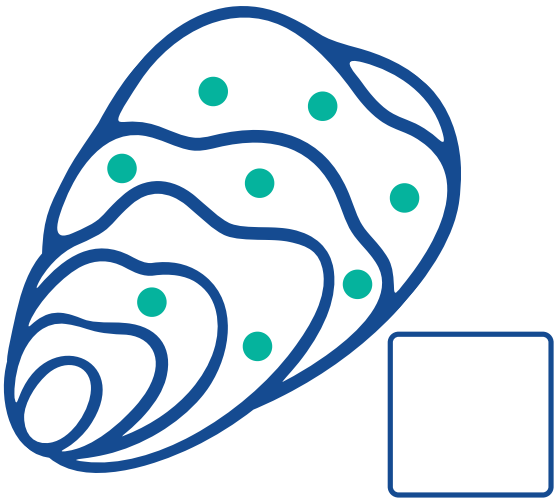

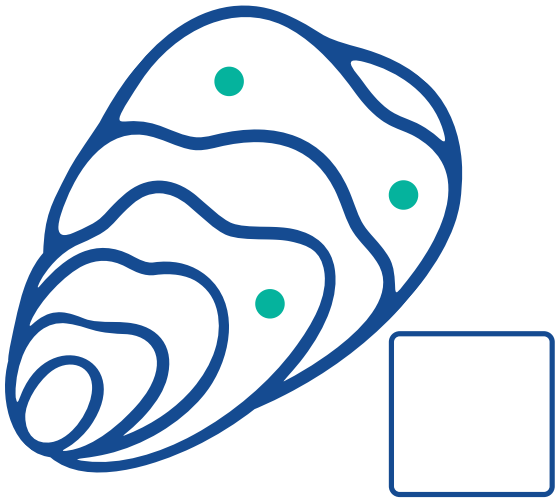

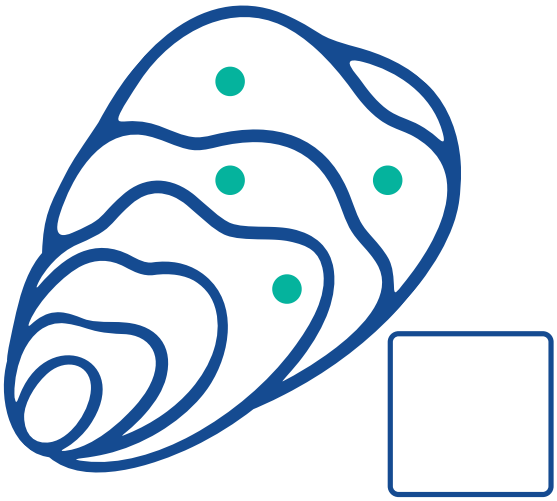

Can you count the spat on shell?

Can you finish the pattern?

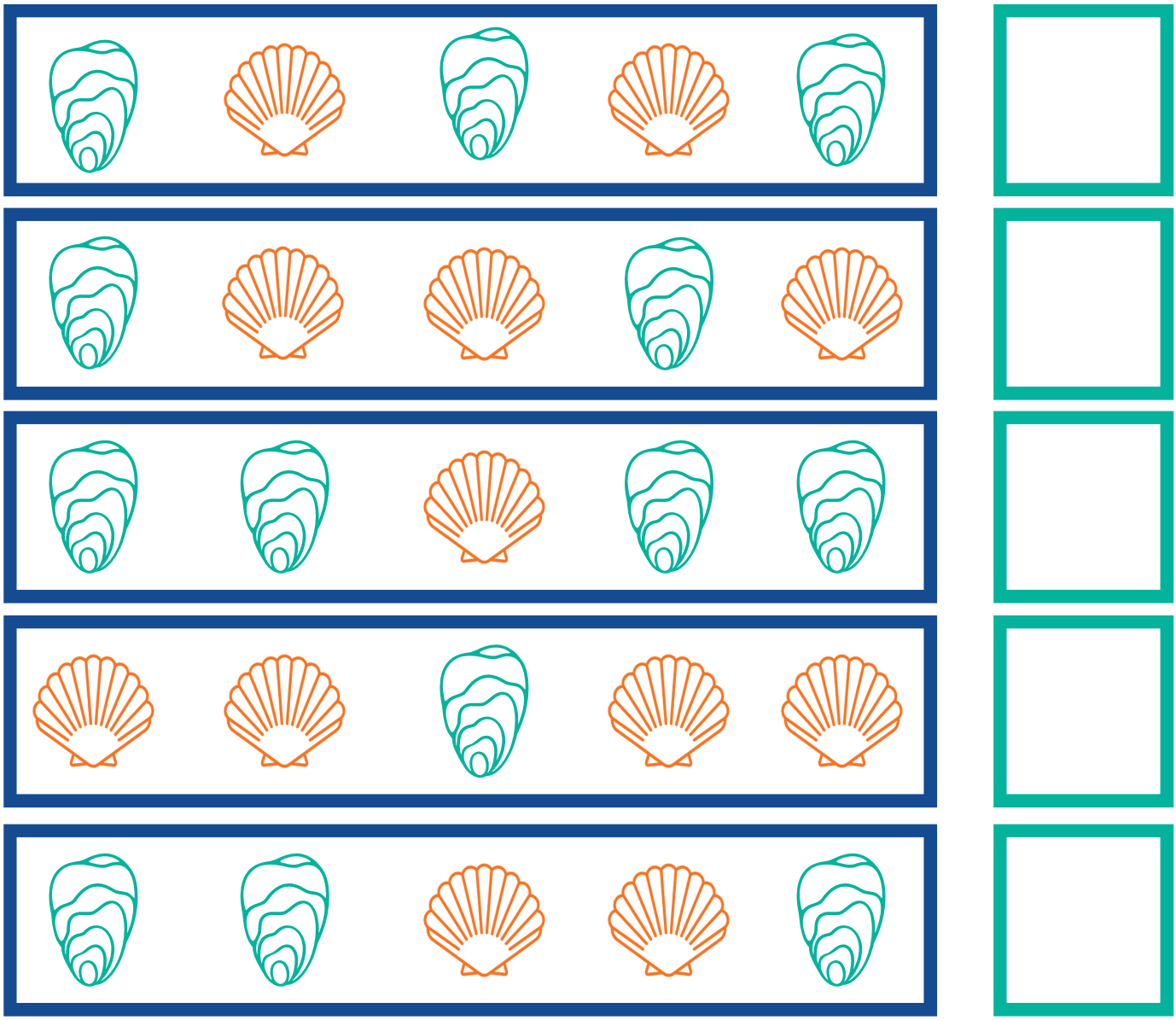

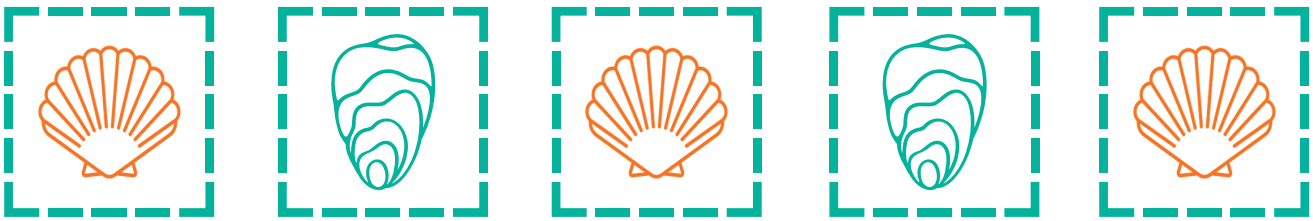

Cut and paste answers:

Can you match the bivalve mollusks?

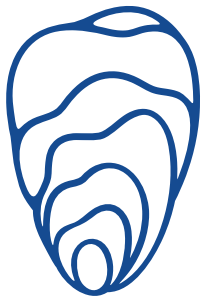

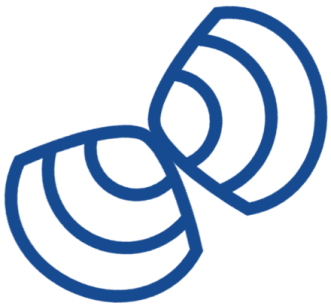

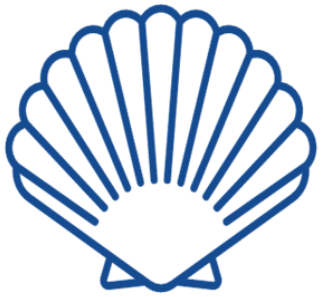

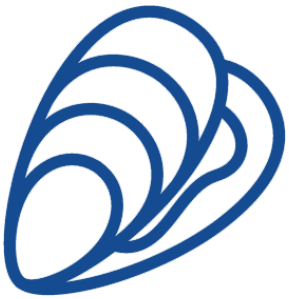

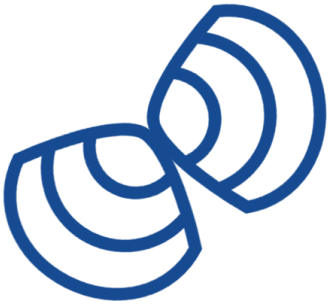

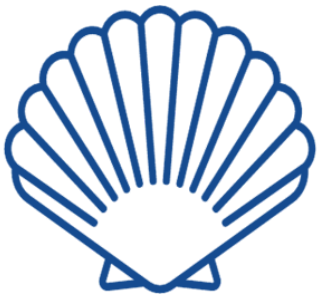

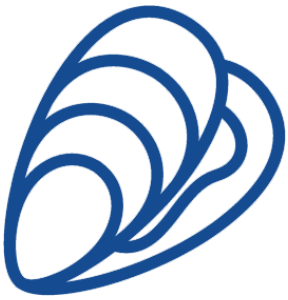

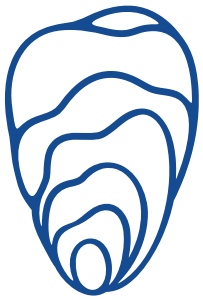

Cornell Cooperative Extension is an equal opportunity, affirmative action educator and employer. Cornell Cooperative Extension is funded in part by Suffolk County through the office of the County Executive and the County Legislature. Learn more at CCESuffolk.org/Marine.

stay connected.
ccemarine@cornell.edu
ccesuffolk.org/marine or backtothebays.org
@ccemarineprogram
@ccemarineprogram
ccemarineprogram