LOBSTER MATH

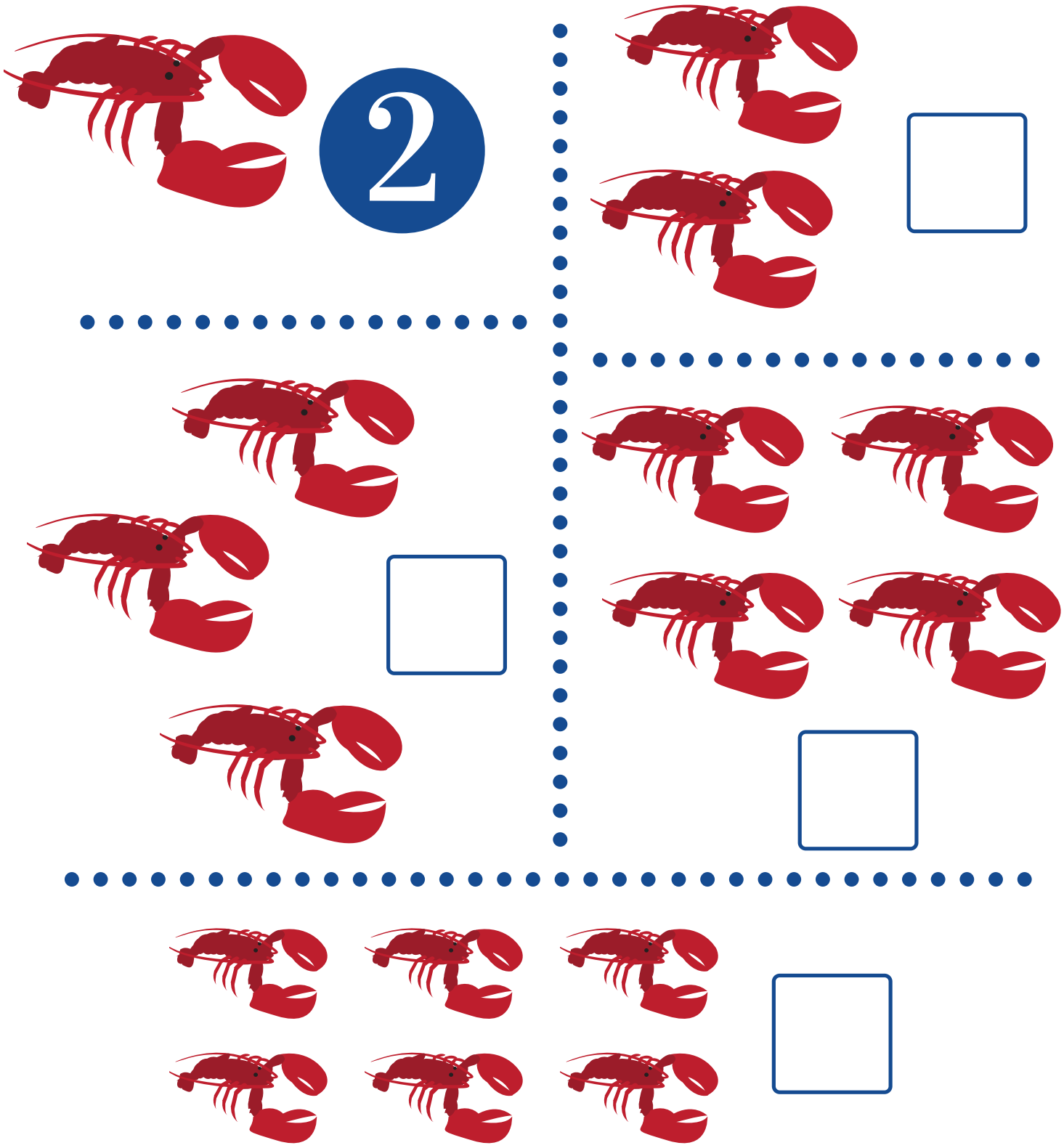

Can you count the claws?

Can you finish the pattern?

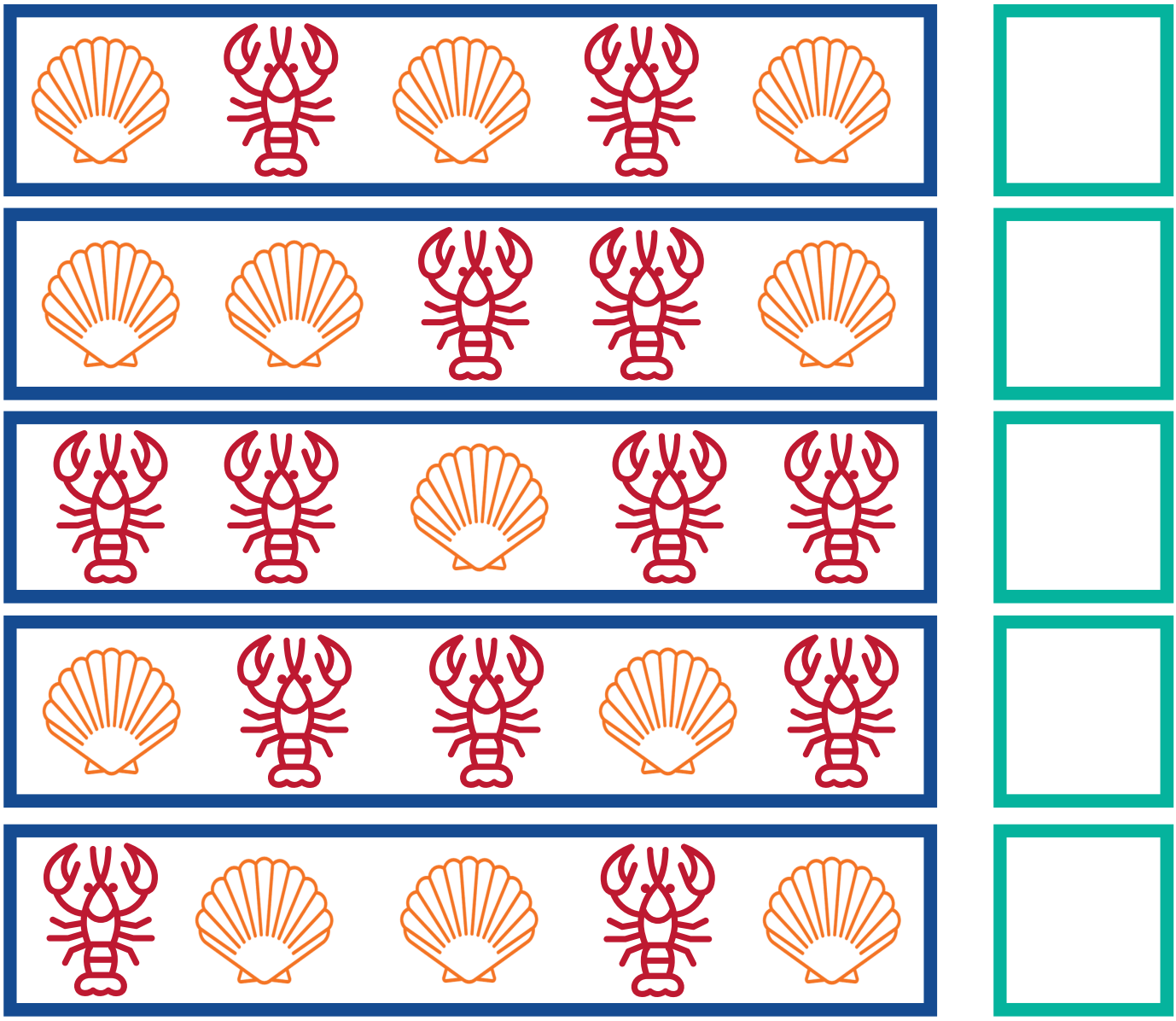

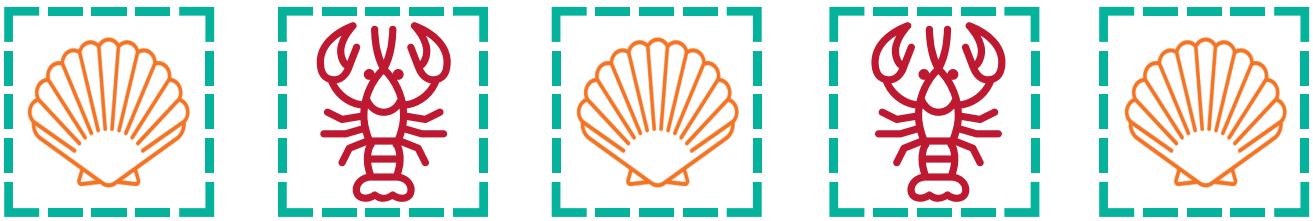

Cut and paste answers: